Name_____Date_____

Compare the following lengths. Tick the correct on.

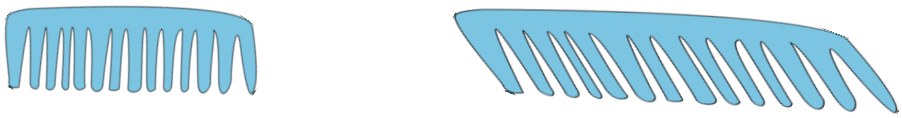

1 Which comb is longer?

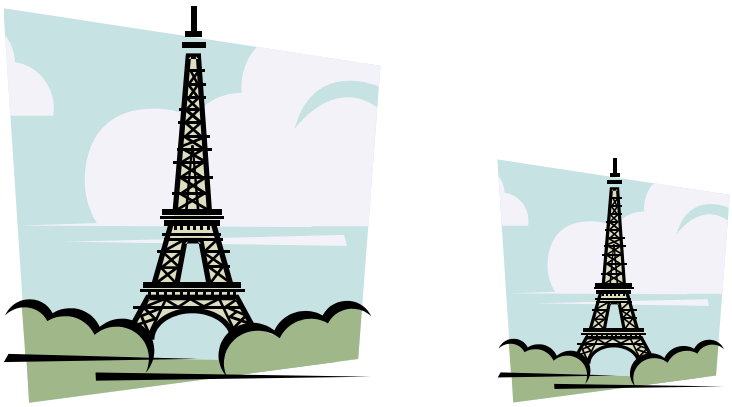

2 Which building is taller?

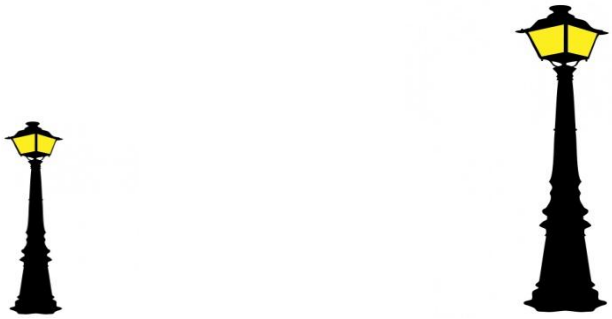

3 Which lamp post is shorter?

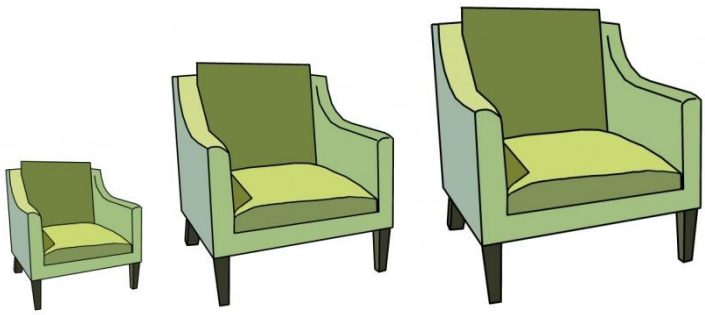

4 Which chair is the shortest?