Area of Rectilinear Shapes by Counting Squares

Name: _____ Date_____

The Area of a shape can be found by counting squares on a grid.

Work out the area of each shape.

Area = squares.	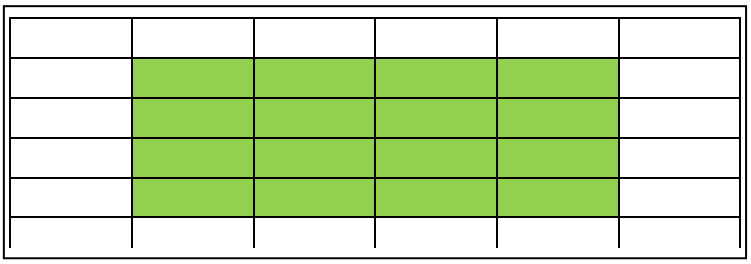
Area = squares.	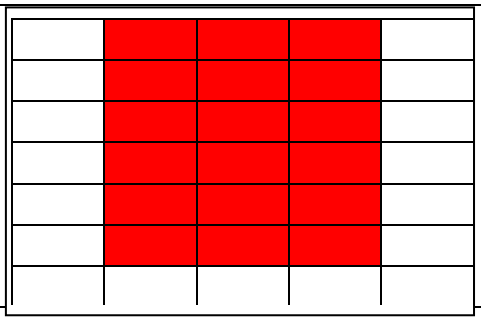
Area = squares.	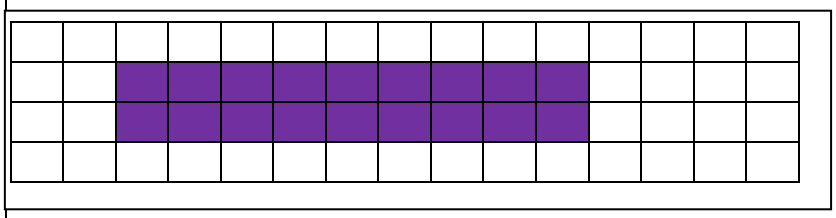
Area = squares.	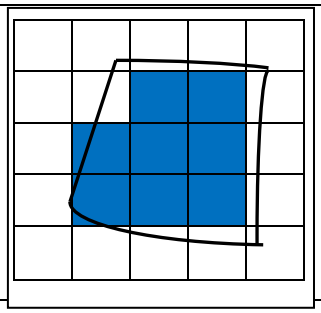
Area = squares.	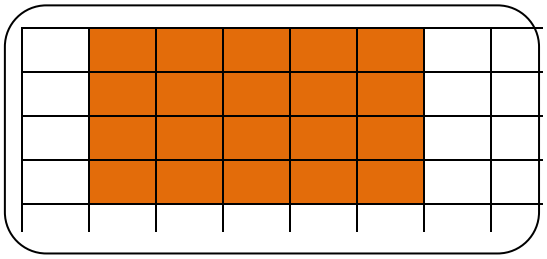