Reception Workbook

Name:

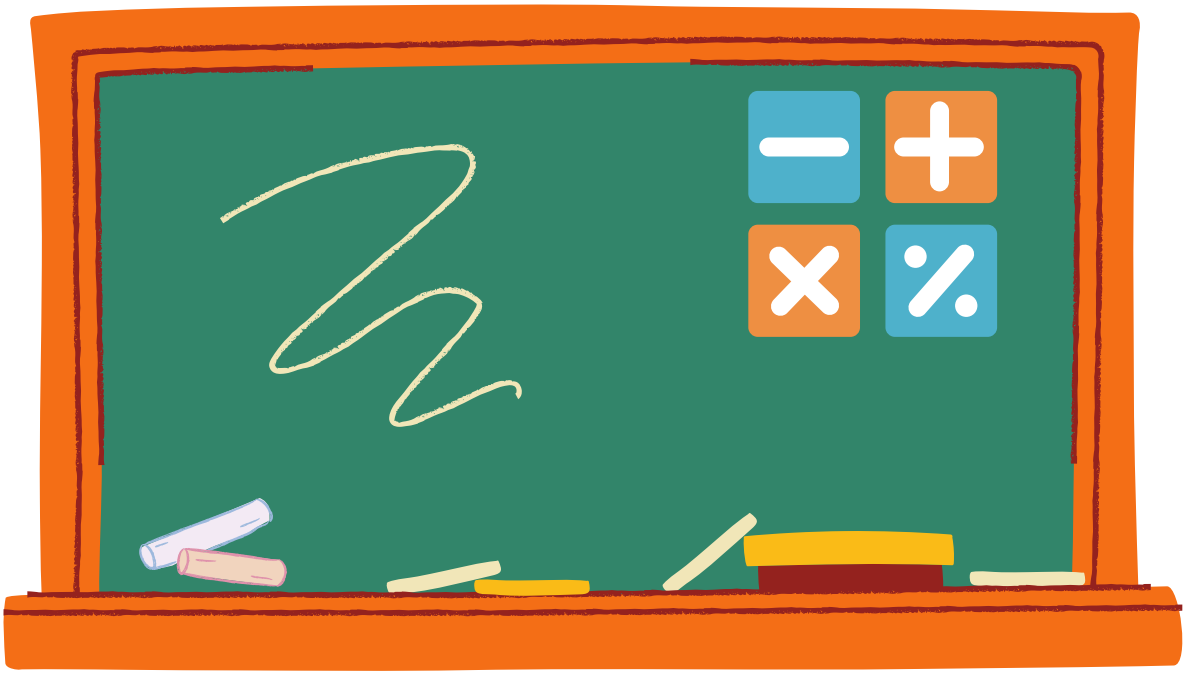

Tick the colors of the rainbow

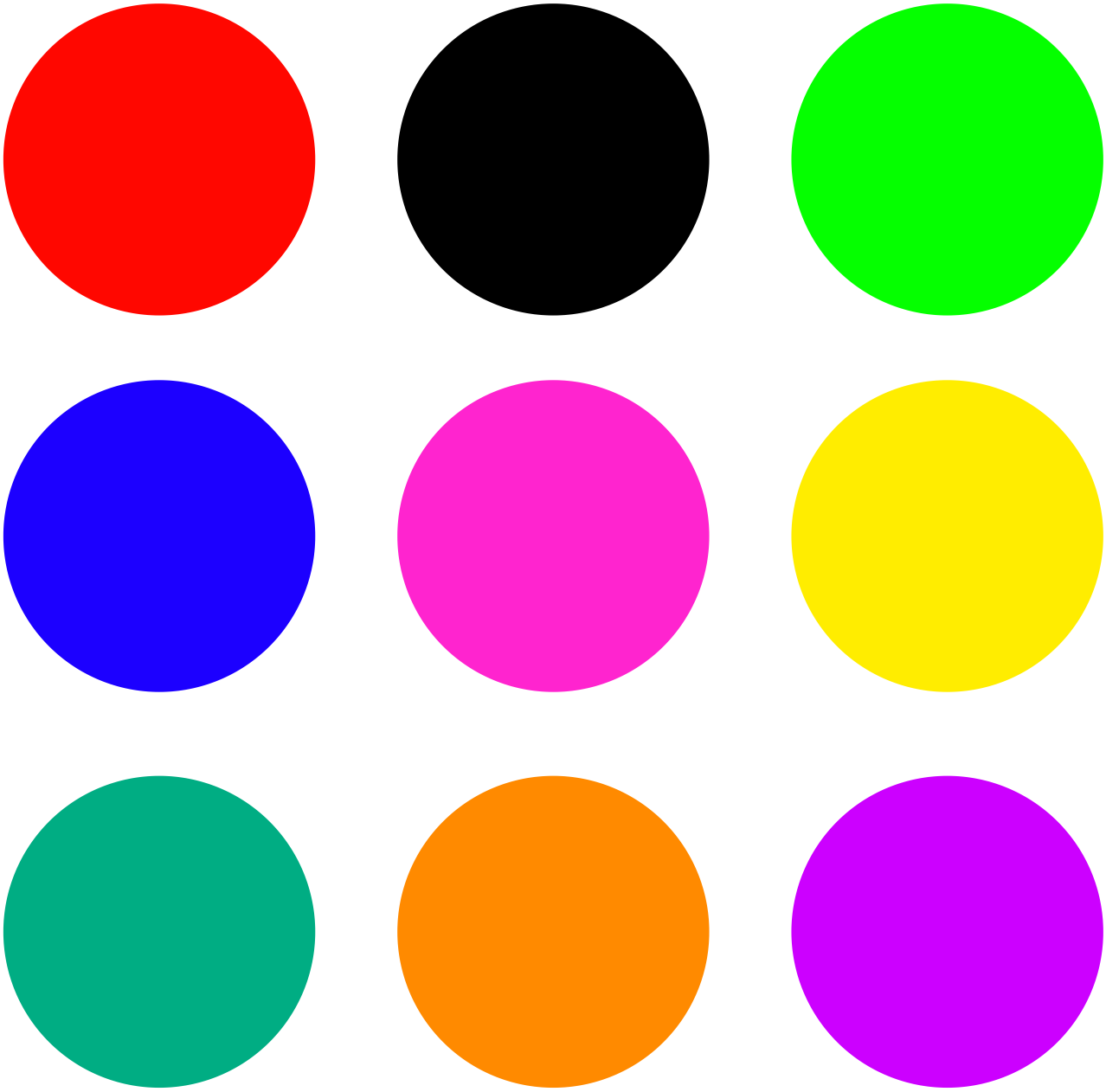

www.starworksheets.co.uk

Circle the numbers under 10

6	13	67
19	8	5
11	49	4
9	67	75

Circle the flowers

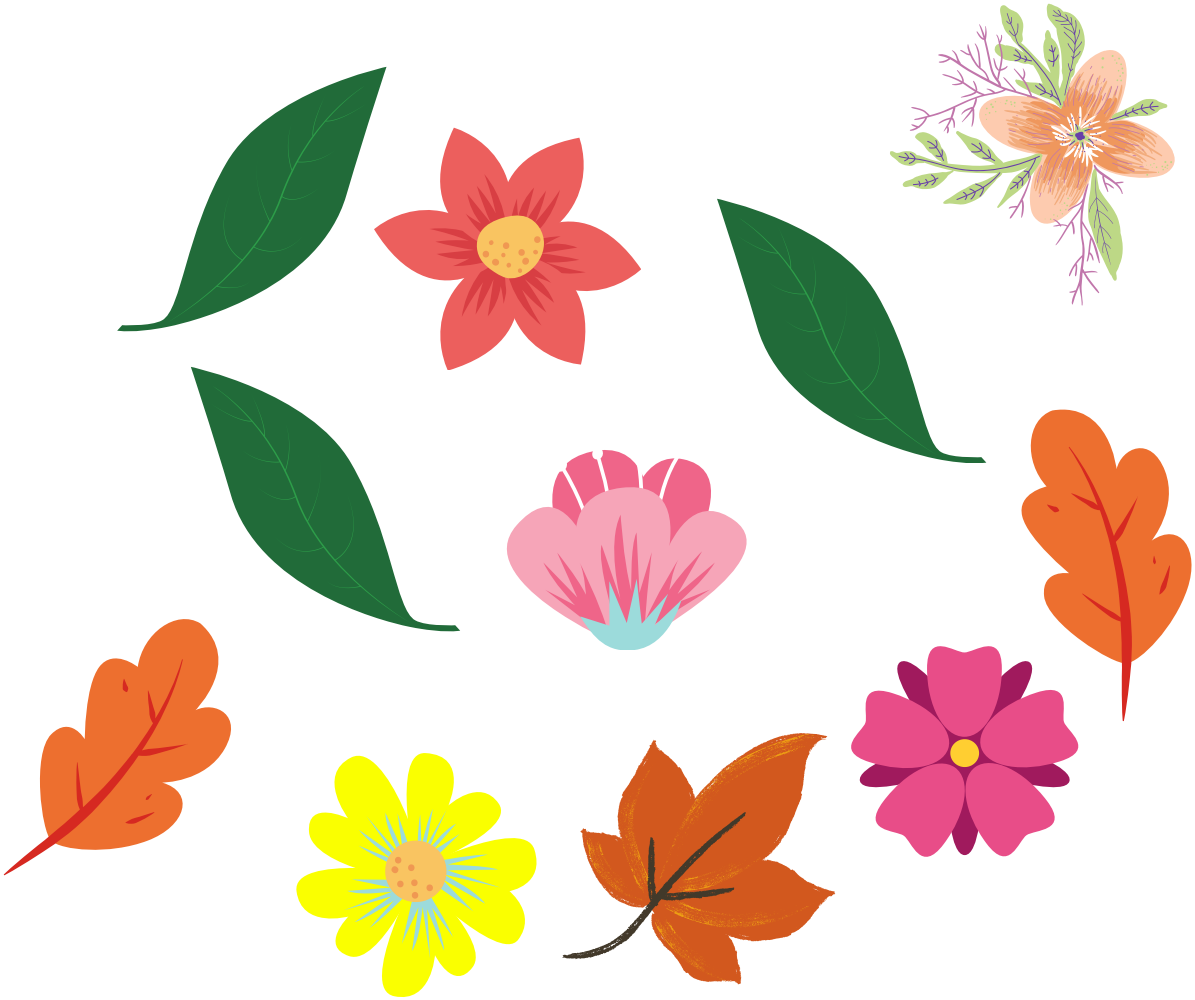

Space Math

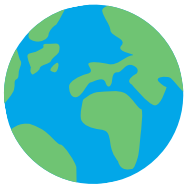

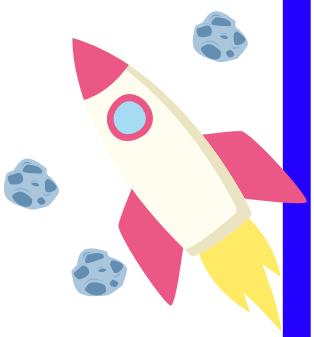

Help the rocket get to earth.
To help it,draw a line to the correct answer.

6 2 9

4 + 2 =

7 5 4

2 + 3 =

1 3 8

5 + 3 =

Monsters Math

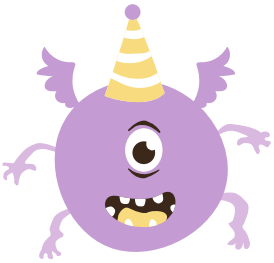

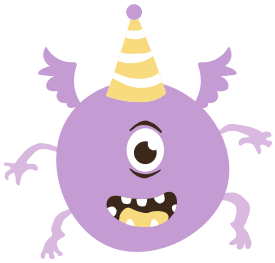

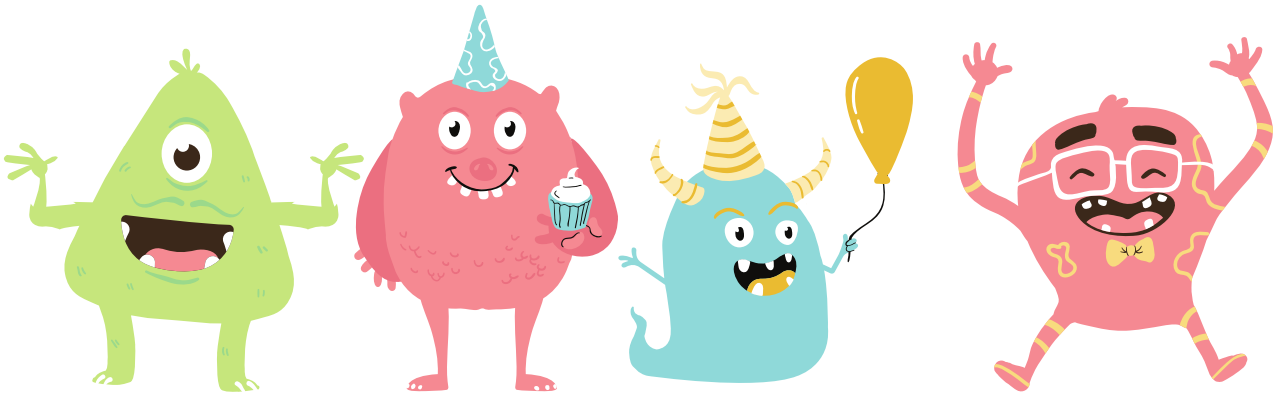

Answer the questions to help the math monster get home.

1 + 5 =	1 + 2 =
3 + 2 =	2 + 5 =
6 + 1 =	4 + 1 =

www.starworksheets.co.uk

Sweet Maths

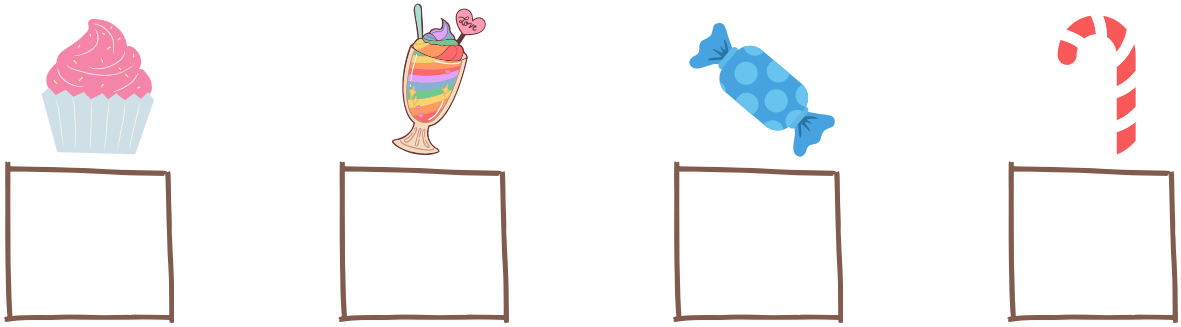

Count how many sweets there are around the page.

Number Values

Color the number that has the bigger value

0 4	6 1
4 3	4 7
7 1	6 2
5 3	9 4

Carry on the Pattern

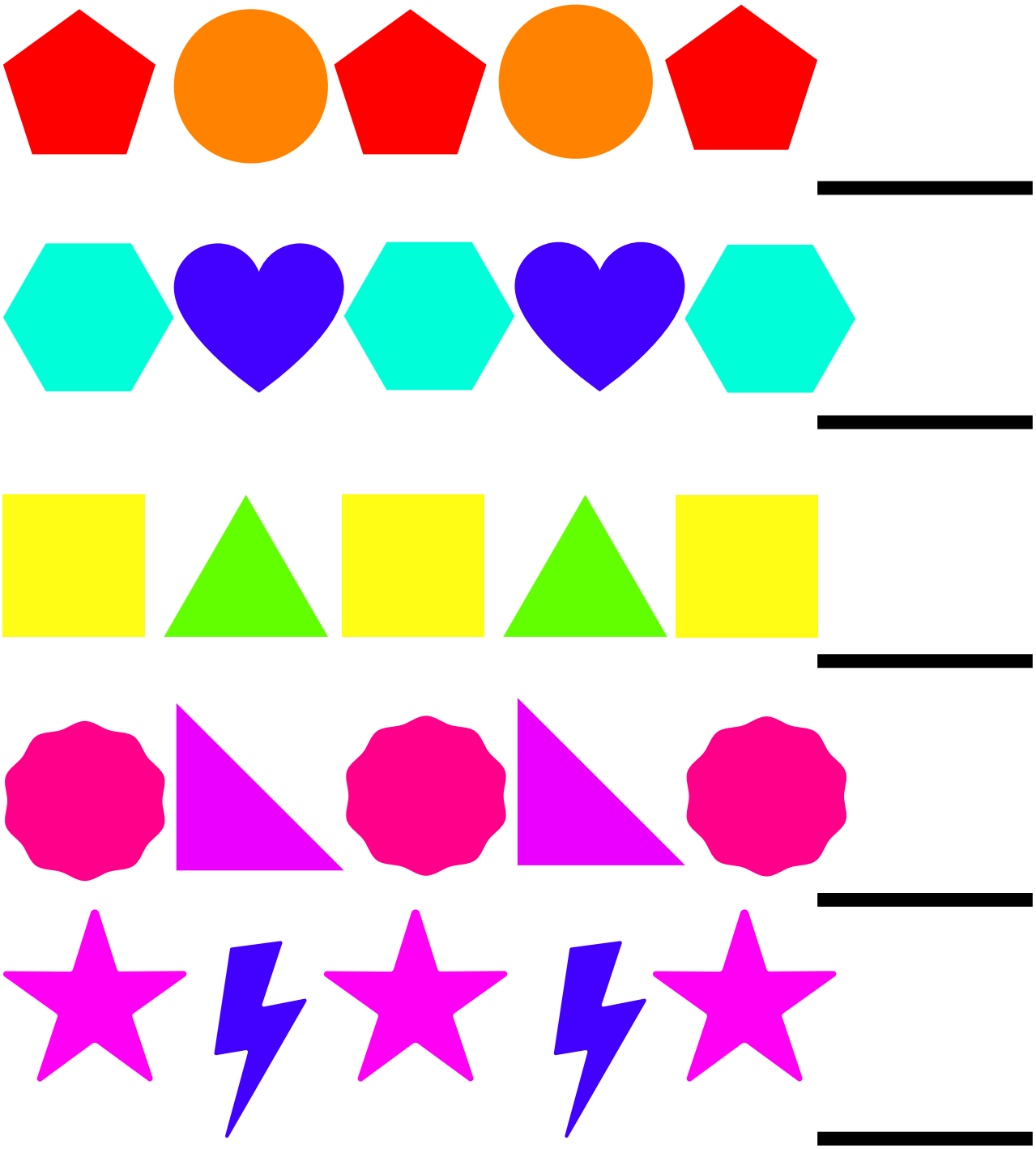

Flower Addition

IT'S RAINING FLOWERS!

Directions: How many flowers do you see? Add them together, then write the correct answer in the box. A sweet treat awaits the first 5 groups to get a perfect score.Remember don`t count the leaves!

PROBLEMS	ANSWERS
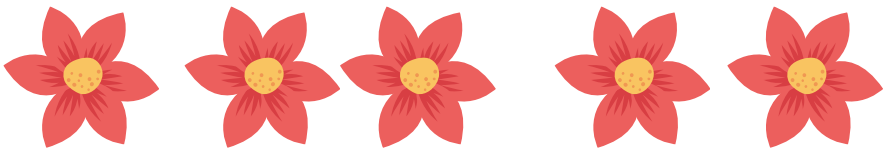	
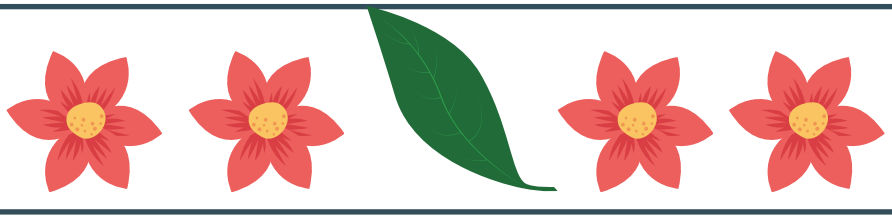	
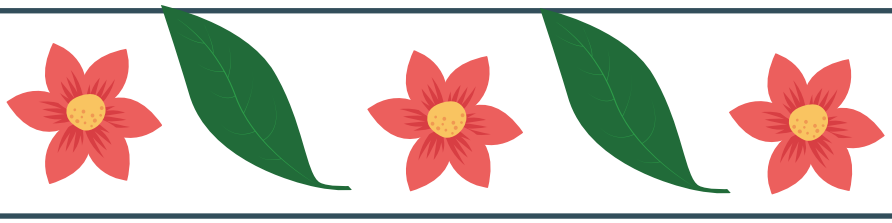	
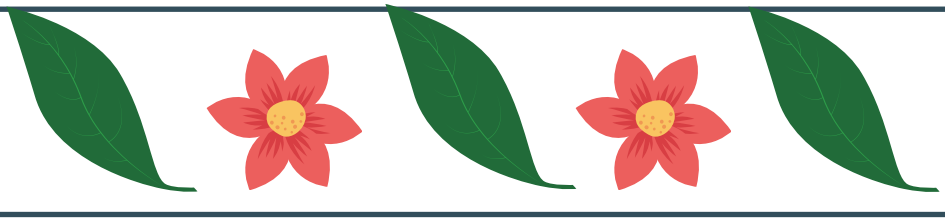	
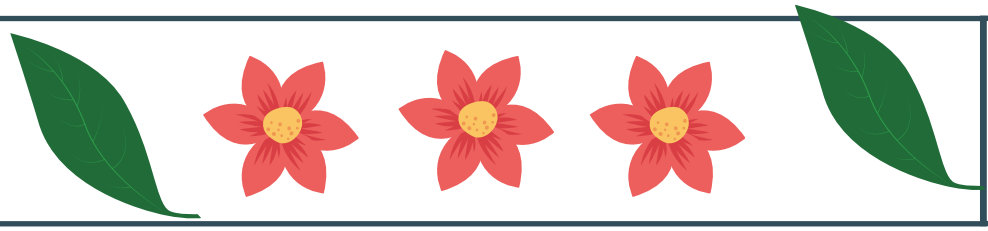	

What doesn't Rhyme?

Circle the words that doesn't rhyme.

RAT
CAT
MAT
WILD

NOPE
BAT
ROPE
HOPE

POOL
NINE
DROOL
FOOL

COAT
DRIVE
BOAT
GOAT

FIGHT
RIGHT
MAN

Colour in the square

Colour the shapes in correctly

Square =

Circle=

Star=