Multiplication

Count the following shapes then double them.

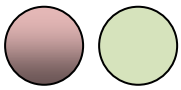 2	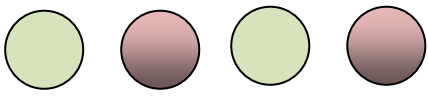 4
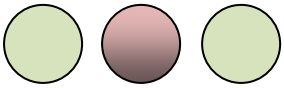	
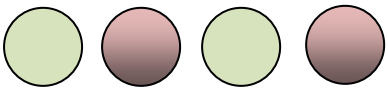	
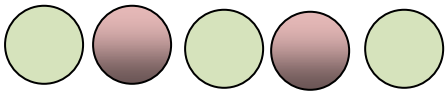	
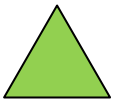	
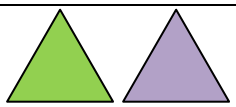	
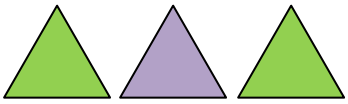	
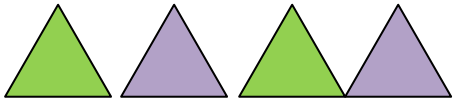	